Name: _____

Classifying Triangles

Directions: Classify each triangle as equilateral, isosceles, scalene, and/or right.

1.

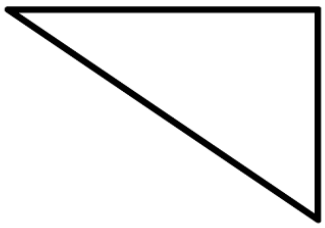

_____

2.

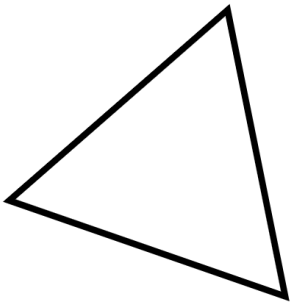

_____

3.

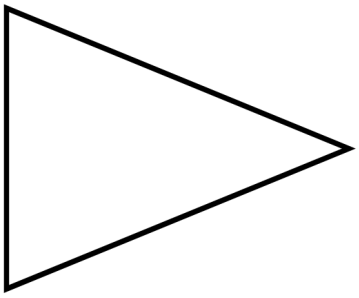

_____

4.

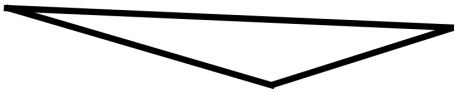

_____

5.

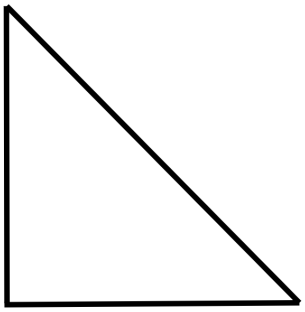

_____

6.

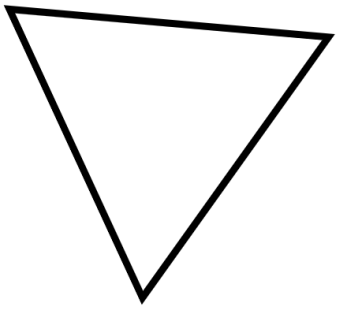

_____

Mashup Math LLC | All Rights Reserved | Get More K-12 Math Worksheets at www.mashupmath.com

ANSWER KEY

1.

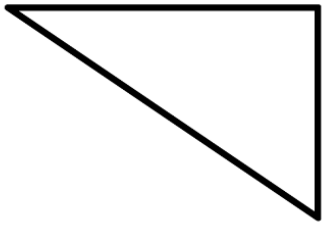

right, scalene

2.

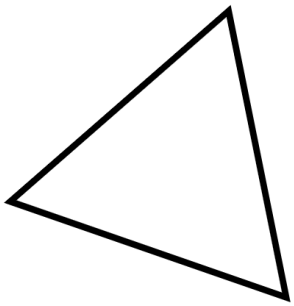

equilateral

3.

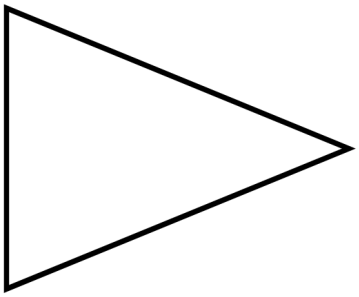

isosceles

4.

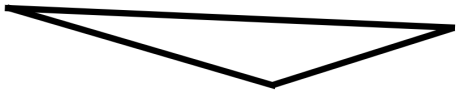

scalene

5.

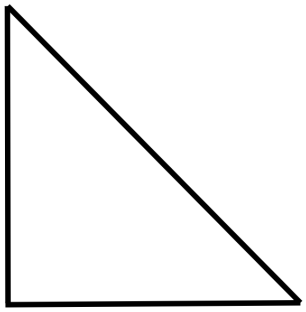

right, isosceles

6.

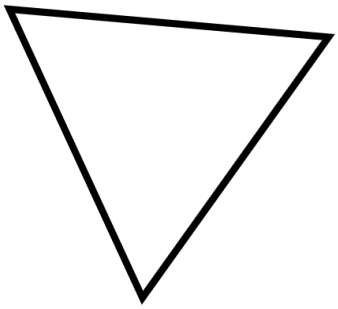

equilateral

Mashup Math LLC | All Rights Reserved | Get More K-12 Math Worksheets at www.mashupmath.com