Name: _____

Counting Using Base Ten Blocks (C)

Directions: Complete the table below. The first example has been completed for you.

Blocks	Tens		Ones		Total
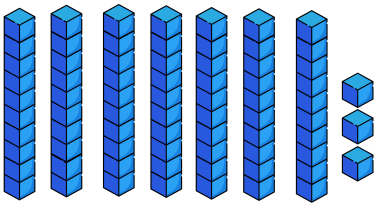	7 tens	+	3 ones	=	73
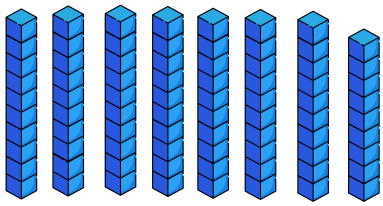	_____ tens	+	_____ ones	=	_____
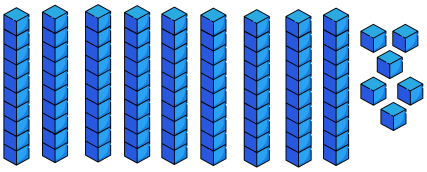	_____ tens	+	_____ ones	=	_____
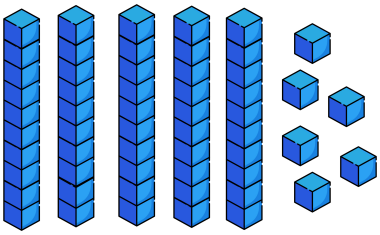	_____ tens	+	_____ ones	=	_____
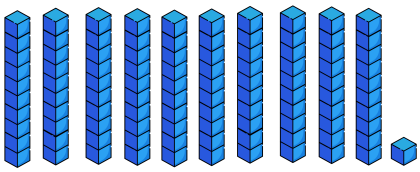	_____ tens	+	_____ ones	=	_____

Mashup Math LLC | All Rights Reserved | Get More K-12 Math Worksheets at www.mashupmath.com

ANSWER KEY

Blocks	Tens		Ones		Total
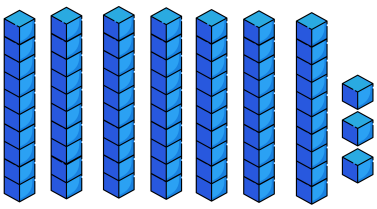	7 tens	+	3 ones	=	73
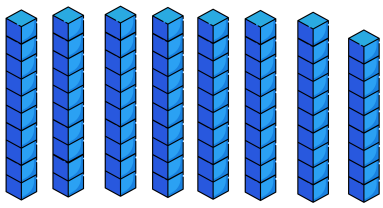	7 tens	+	9 ones	=	79
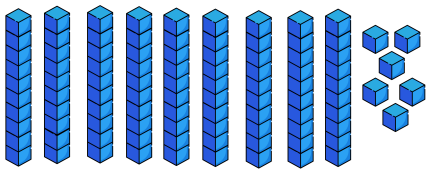	9 tens	+	6 ones	=	96
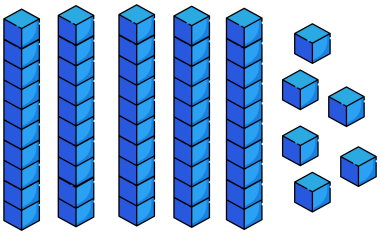	5 tens	+	6 ones	=	56
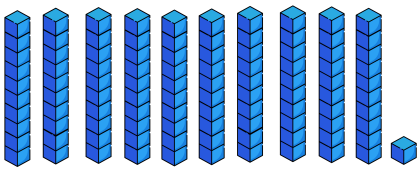	10 tens	+	1 ones	=	101

Mashup Math LLC | All Rights Reserved | Get More K-12 Math Worksheets at www.mashupmath.com