Name: _____

Making Double Bar Graphs

5th and 6th grade students voted on their favorite lunch items and recorded the results in the table below. Using the data table, create a double bar graph.

Lunch Item	Student Votes	
	5th Grade	6th Grade
Hamburger	12	16
Grilled Cheese	6	10
Tacos	24	12
Chocolate Milk	14	22
Fruit	8	18

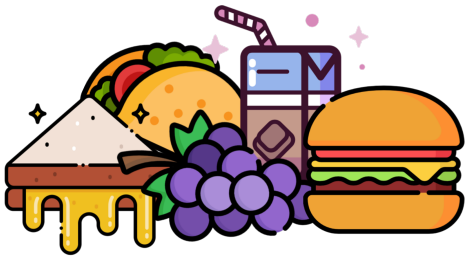

Title: _____

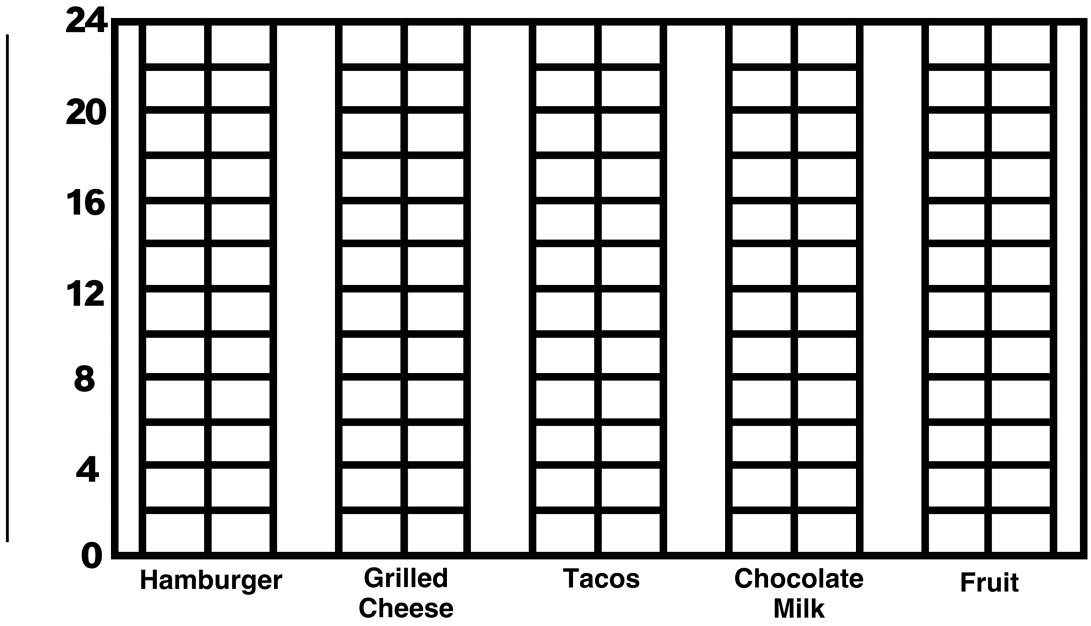

_____

☐ = _____

☐ = _____

Mashup Math LLC | All Rights Reserved | Get More K-12 Math Worksheets at www.mashupmath.com

ANSWER KEY

Title: Favorite Lunch Items

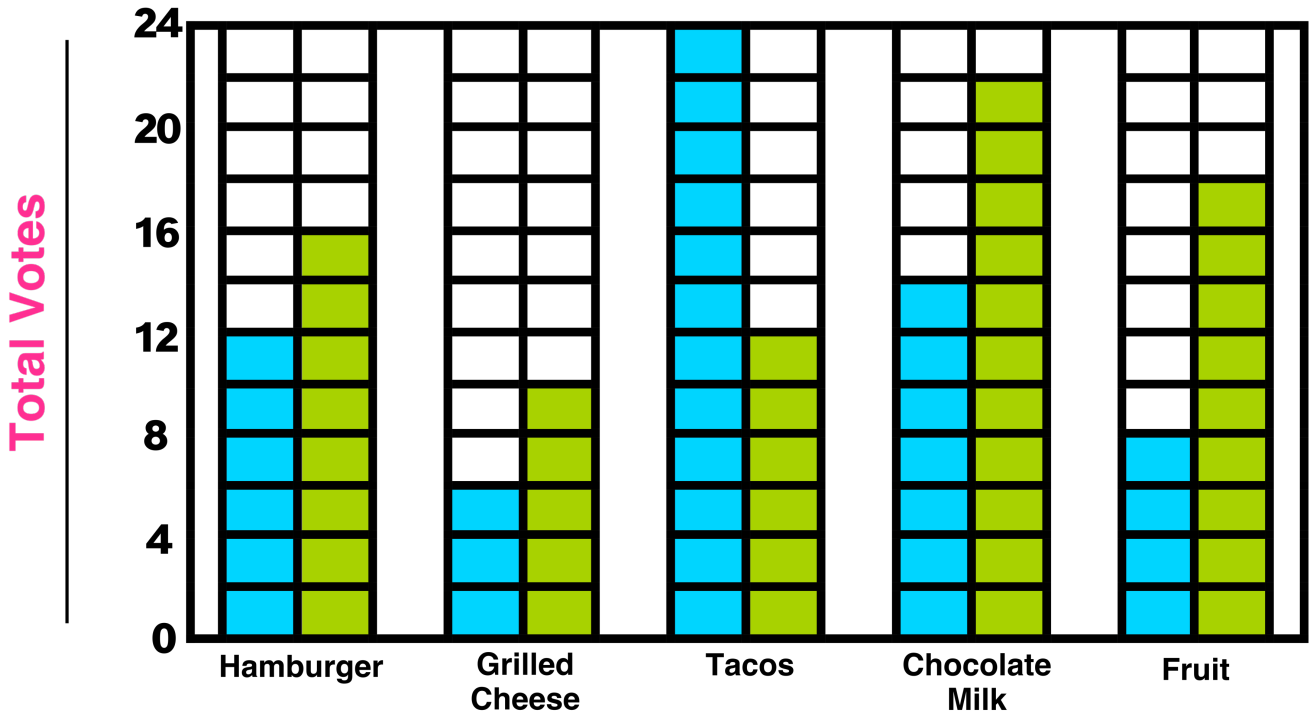

= 5th Grade Students

= 6th Grade Students

Mashup Math LLC | All Rights Reserved | Get More K-12 Math Worksheets at www.mashupmath.com