Name: _____

Making Double Bar Graphs

5th Grade boys and girls voted on their favorite hobbies and recorded the data in the table below. Using the data table, create a double bar graph.

Hobby	Student Votes	
	Boys	Girls
Video Games	90	95
Arts and Crafts	40	70
Music	55	70
Hiking	100	100
Cooking	120	40

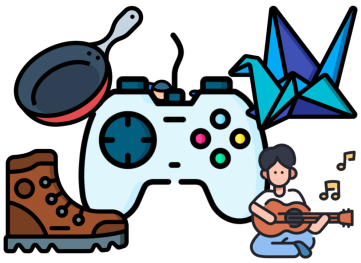

Title: _____

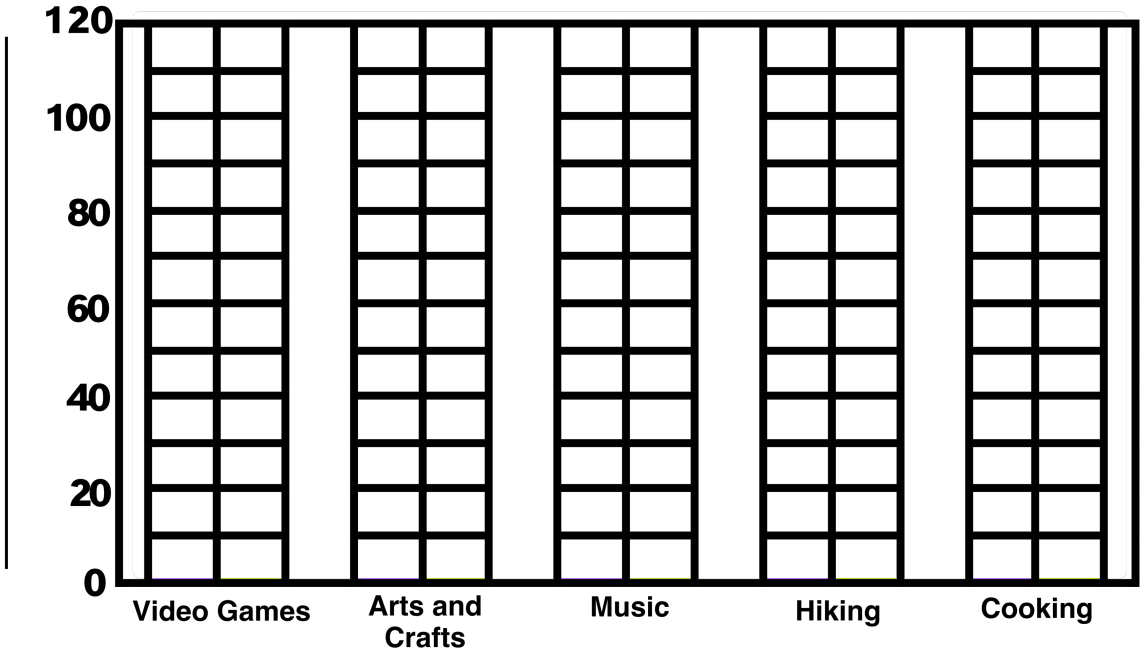

_____

☐ = _____

☐ = _____

Mashup Math LLC | All Rights Reserved | Get More K-12 Math Worksheets at www.mashupmath.com

ANSWER KEY

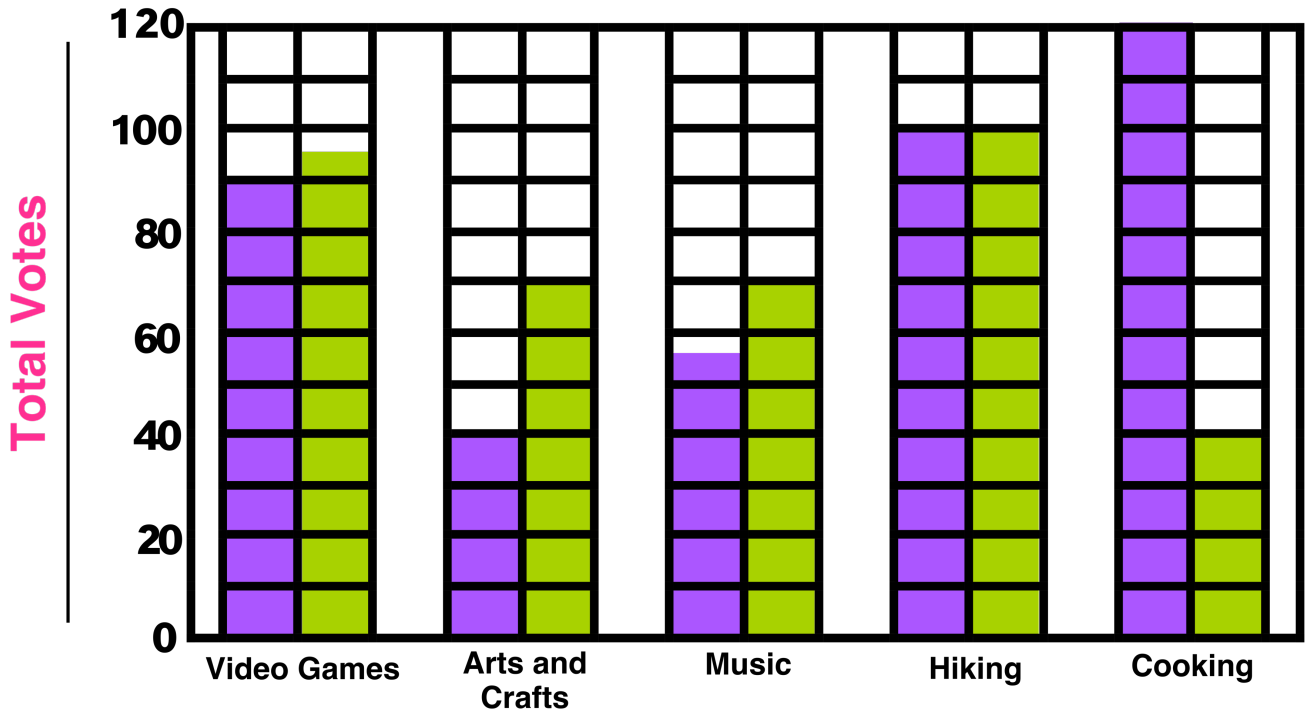

Title: Favorite Hobbies

= Boys

= Girls

Mashup Math LLC | All Rights Reserved | Get More K-12 Math Worksheets at www.mashupmath.com